Count the Hundred Flats

Name: _____ Date: _____

Count the hundred flats and write the total — Hundred Flats

1)

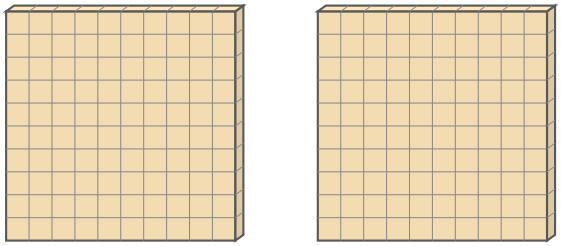

_____

2)

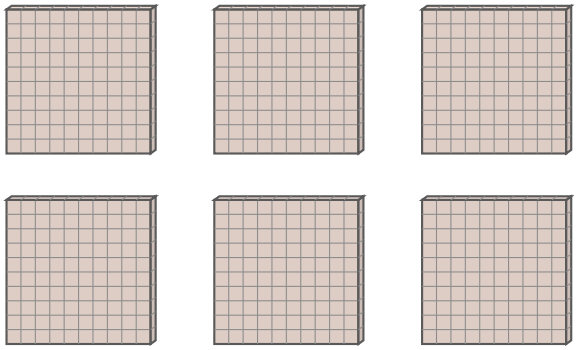

_____

3)

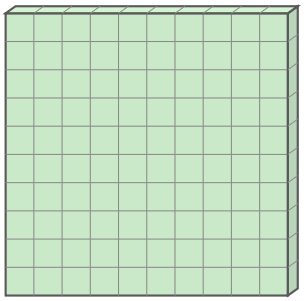

_____

4)

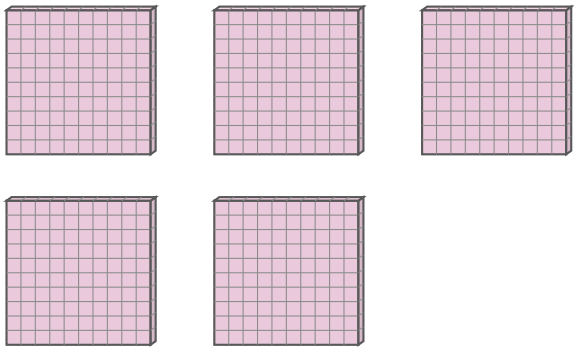

_____

5)

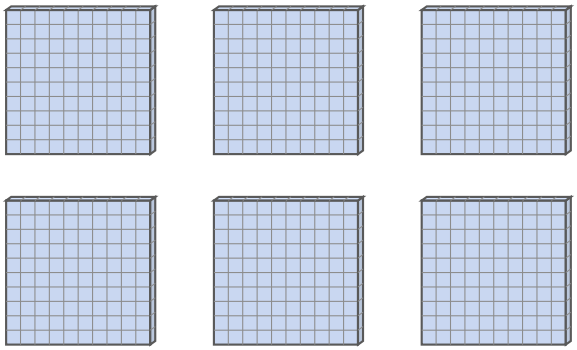

_____

6)

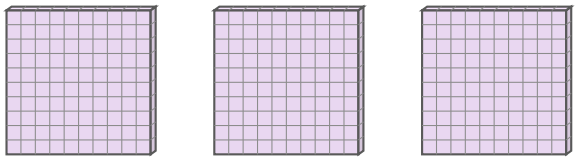

_____

ColorWithEva.com
Free for personal & classroom use

Answer Key

1) 200

2) 600

3) 100

4) 500

5) 600

6) 300

ColorWithEva.com
Free for personal & classroom use