# Count the Hundred Flats

Name: _____ Date: _____

Count the hundred flats and write the total — Hundred Flats

**1)**

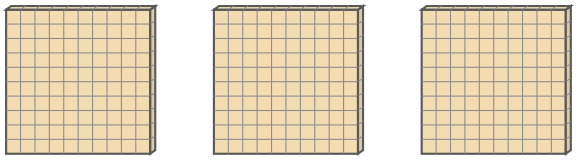

_____

**2)**

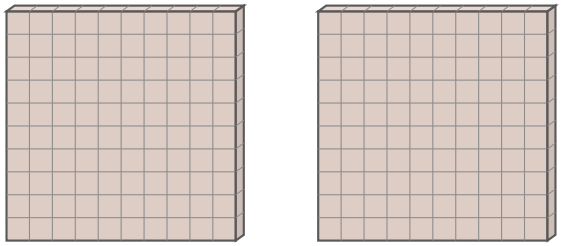

_____

**3)**

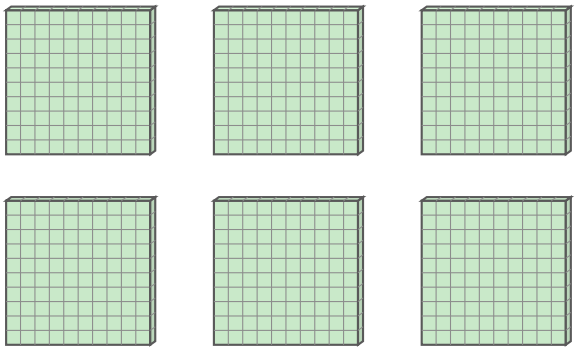

_____

**4)**

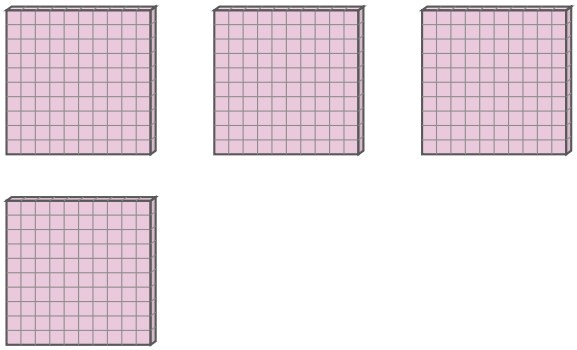

_____

**5)**

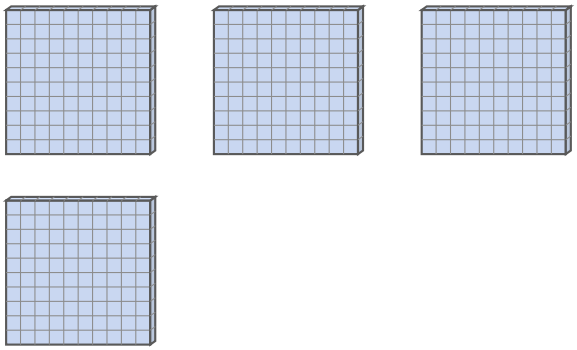

_____

**6)**

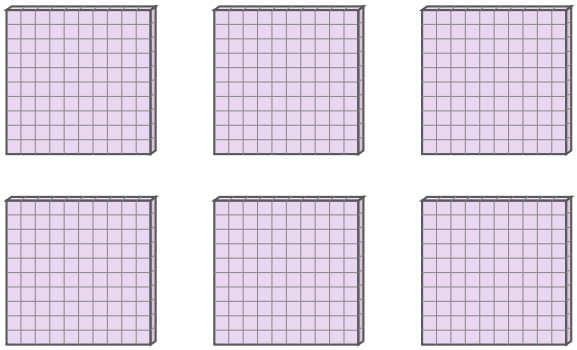

_____

ColorWithEva.com
Free for personal & classroom use

# Answer Key

**1)** 300

**2)** 200

**3)** 600

**4)** 400

**5)** 400

**6)** 600

ColorWithEva.com
Free for personal & classroom use