Count the Tens Rods

Name: _____ Date: _____

Count the tens rods and write the total — Tens Rods

1)

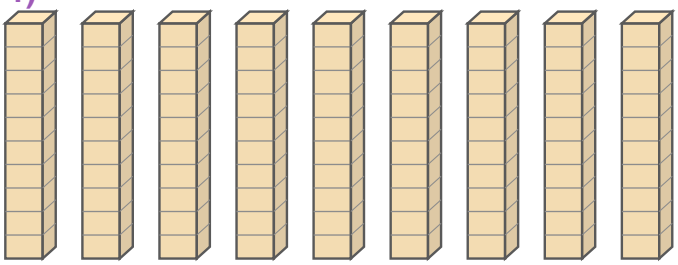

_____

2)

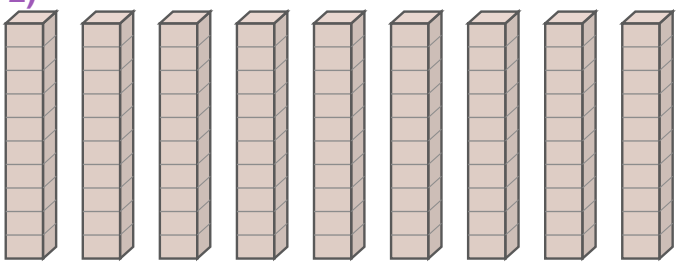

_____

3)

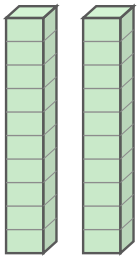

_____

4)

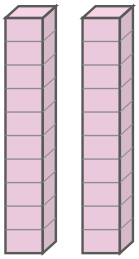

_____

5)

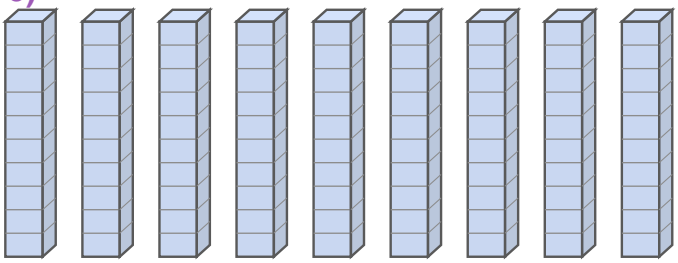

_____

6)

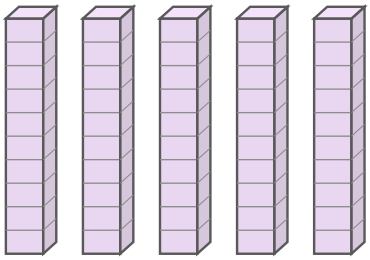

_____

7)

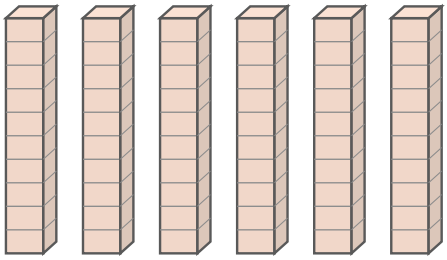

_____

8)

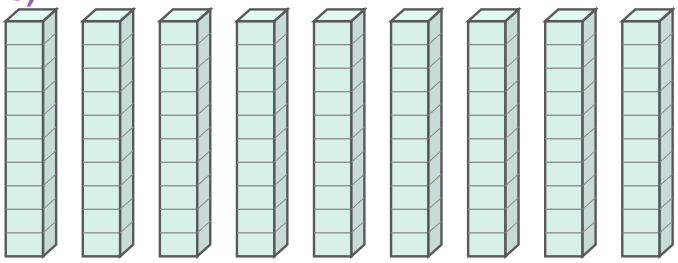

_____

ColorWithEva.com
Free for personal & classroom use

Answer Key

1) 90

2) 90

3) 20

4) 20

5) 90

6) 50

7) 60

8) 90

ColorWithEva.com
Free for personal & classroom use