Identify the Fraction

Name: _____ Date: _____

Circle the picture that shows each fraction. — Up to Sixths

1) $\frac{3}{5}$

A.
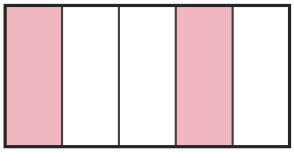

B.
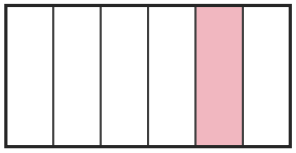

C.
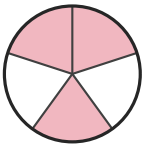

D.
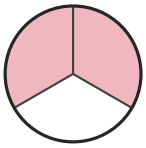

2) $\frac{2}{4}$

A.
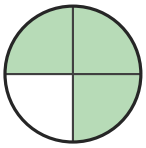

B.
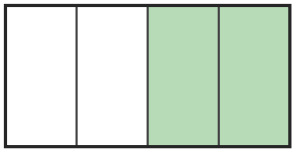

C.
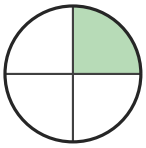

D.
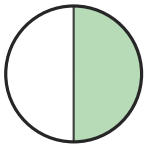

3) $\frac{1}{3}$

A.
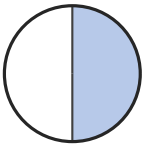

B.
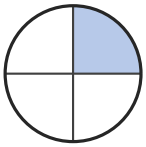

C.
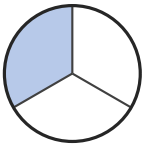

D.
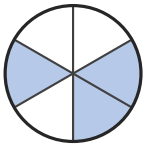

4) $\frac{3}{6}$

A.
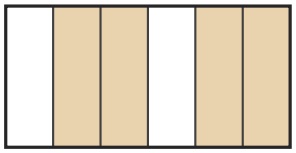

B.
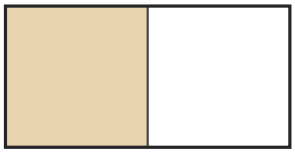

C.
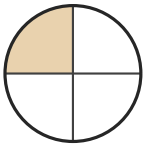

D.
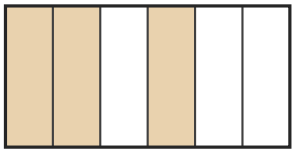

5) $\frac{4}{6}$

A.
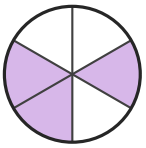

B.
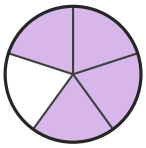

C.
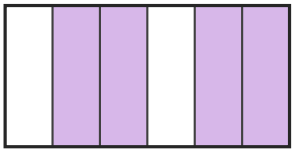

D.
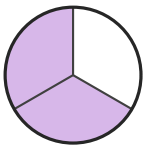

6) $\frac{3}{5}$

A.
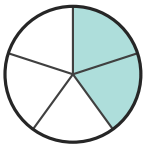

B.
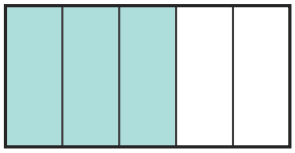

C.
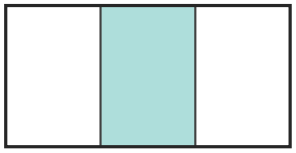

D.
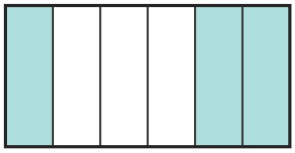

ColorWithEva.com
Free for personal & classroom use

Answer Key

1) C. (3/5)

2) B. (2/4)

3) C. (1/3)

4) D. (3/6)

5) C. (4/6)

6) B. (3/5)

ColorWithEva.com
Free for personal & classroom use