Shape Patterns

What comes next? • #02

Name: _____ Date: _____

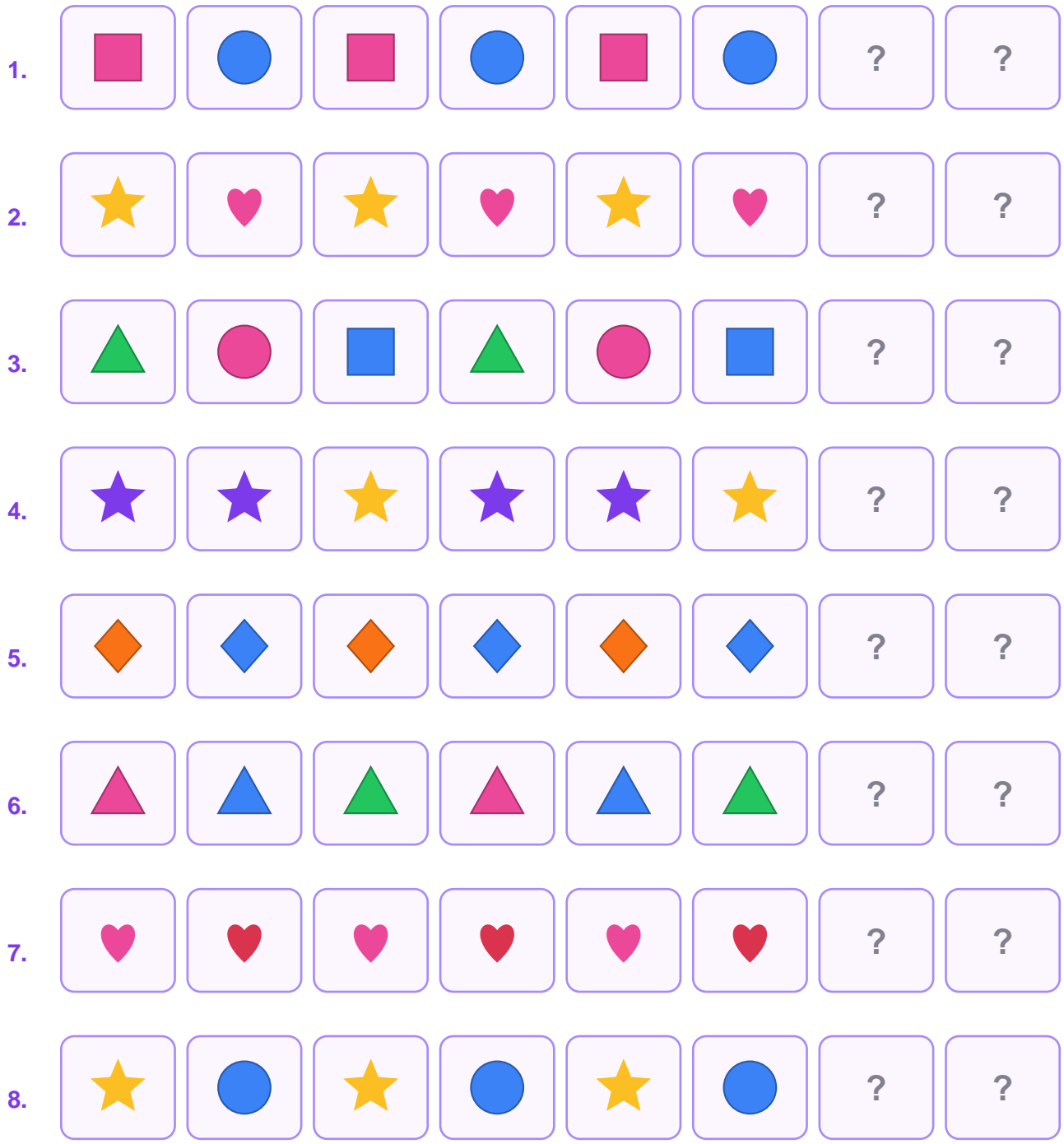

Look at each row of patterns. Draw what comes next in the empty boxes.

ColorWithEva.com
Free for personal & classroom use

Shape Patterns

What comes next? • #02

Answer Key

1. 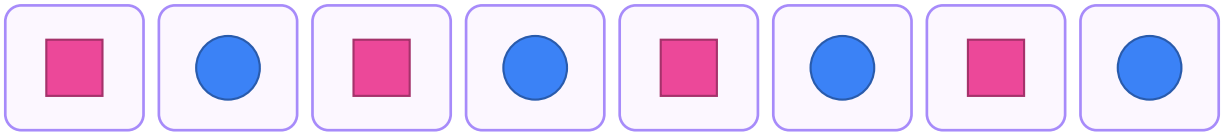

2. 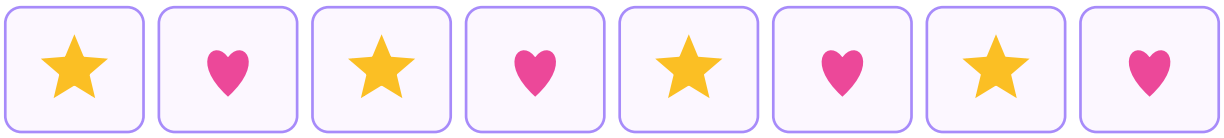

3. 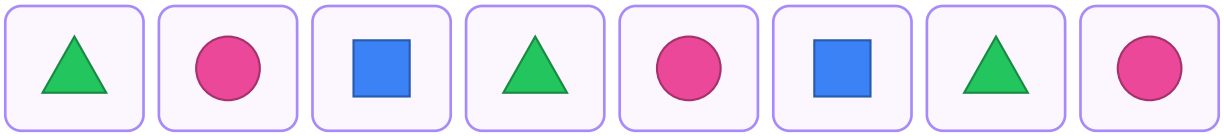

4. 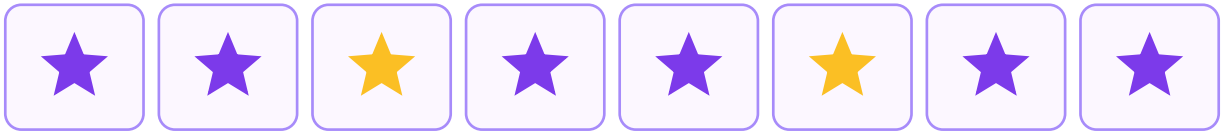

5. 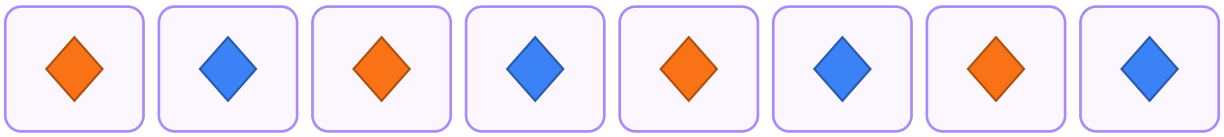

6. 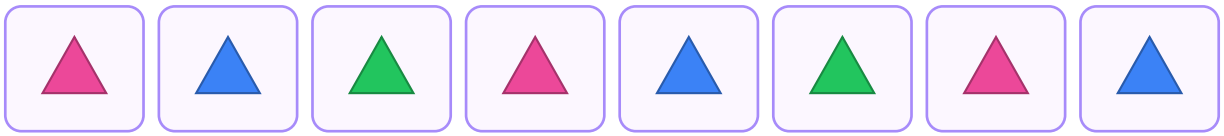

7. 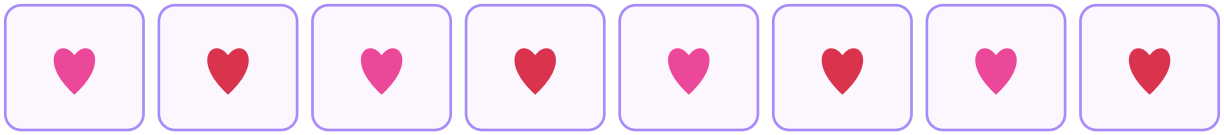

8. 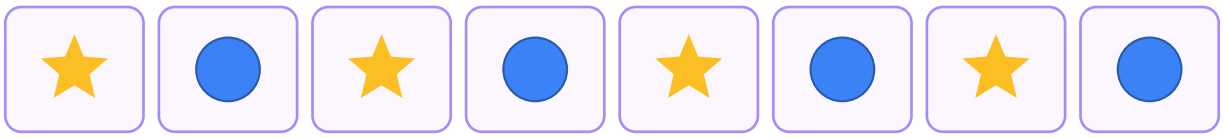

ColorWithEva.com
Free for personal & classroom use